Reading from a scale using multiplication

Name:	Class:	Date:

Mark	/ 10	%

1)

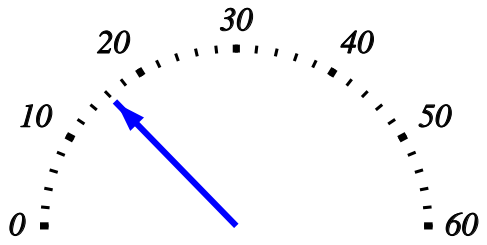

Read the number shown on the scale [1]

2)

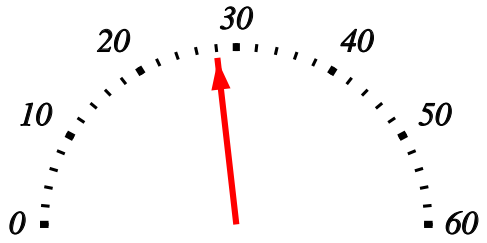

Read the number shown on the scale [1]

3)

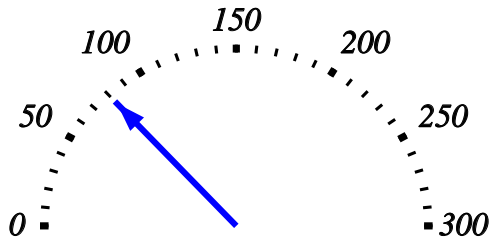

Read the number shown on the scale [1]

Copyright Mathster.com 2014. Licensed by Your School with permission to redistribute

4)

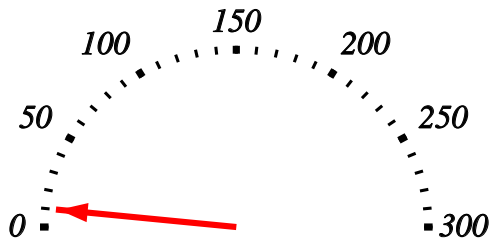

Read the number shown on the scale [1]

5)

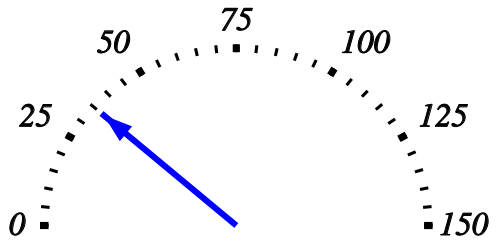

Read the number shown on the scale [1]

6)

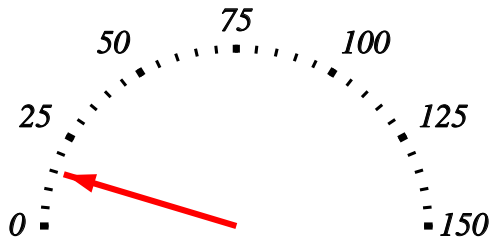

Read the number shown on the scale [1]

Copyright Mathster.com 2014. Licensed by Your School with permission to redistribute

7)

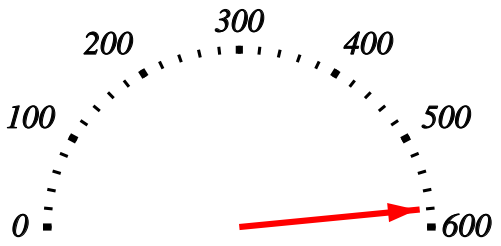

Read the number shown on the scale [1]

8)

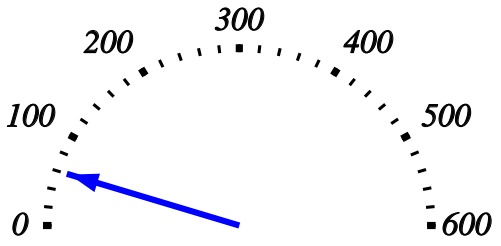

Read the number shown on the scale [1]

9)

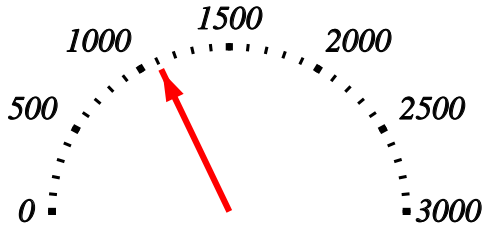

Read the number shown on the scale [1]

Copyright Mathster.com 2014. Licensed by Your School with permission to redistribute

10)

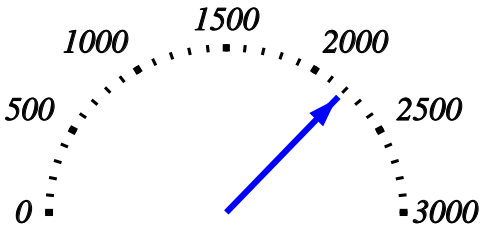

Read the number shown on the scale [1]

Copyright Mathster.com 2014. Licensed by Your School with permission to redistribute

Solutions for the assessment Reading from a scale using multiplication

1) 16

2) 28

3) 80

4) 10

5) 35

6) 15

7) 580

8) 60

9) 1100

10) 2200

Copyright Mathster.com 2014. Licensed by Your School with permission to redistribute